AnandNiketan
Maninagar Campus

Grade: II	Subject : Math	Date :
Name :	**Practice Worksheet-V**	**(Term -III)** **Chapter No. : 2,3,4**
Syllabus for PT-5 (Term -3) Ch-2 Measurement Ch -3 Geometry Ch -4 Time	Written Test - 20 marks Date : 24-02-20	Assessment activity Dictation-1 (Ch-3 (Term-3))- 30-01-20 First in Math – 10 Marks Math lab - 5 marks Mental math - 5 marks(24-02-20)

Q1. Fill in the blanks:

1) There are _____ days in a Week.

2) Half an hour is _____ minutes.

3) 1 leap year = _____ days

4) A _____ has no end points.

5) Quarter past 6 is written as = _____

6) The long hand of the clock is called the _____.

7) A_____ has two end points and definite length.

Q2. Convert the following:

1) 5m 20 cm = _____ cm

2) 8 l = _____ml

3) 1 kg = 500g + _____ g

4) 22 m = _____ cm

5) 23 kg = _____ g

6) 4.3 m = _____ cm

Q3.Draw the hands and show the time:

1) 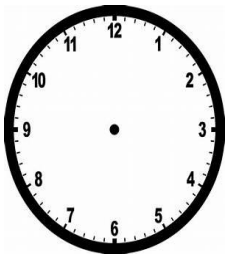

7 :15

2) 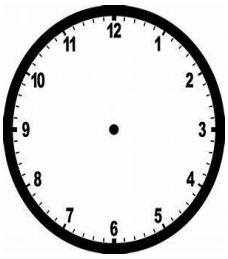

11: 45

3) 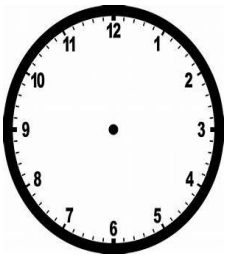

9:30

Q4. Story sum:

1) Sima drinks 525 ml of juice in the morning and 326 ml in the evening how much juice does she drink in a day?

Step 1: _____ **Step 2:** _____ **Step 3:** _____ **Ans:**_____	

Q.5 Answer the following :

(1) Which month comes after two months of April? _____

(2) Sixth day of the week is _____

(3) Priya plays for 1 hour. She comes back home at 5:30.So at what time did she starts playing? _____

(4) How many days are there altogether in the months of May and June? _____

(5) The quantity of water in a bucket measures in _____ (ml / l)

(6) If now it is 4:30, then what will be time after 30 minutes?

Q 6. Write the time:

1) 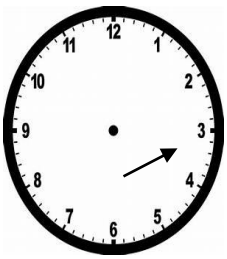

_____

2) 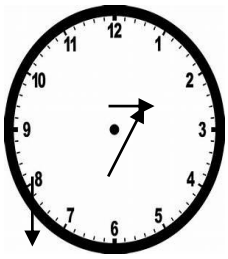

_____

3) 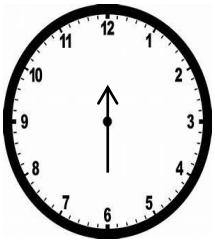

_____

Q7. Name the points and line segments in each of the following figures:

(1)

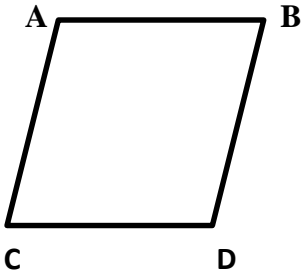

(2)

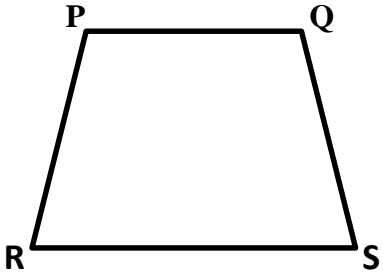

Points : _____ Points : _____

Line segments : _____ Line segments : _____

Q8. HOTS:

1) Mishti shares her birthday with Chacha Nehru 10 days after her birthday is Manya's birthday. When will be Manya's birthday celebrated on?

Ans._____.

.